Name: _____

Lunar Phase Simulator – Assessment Questions

Question 1:

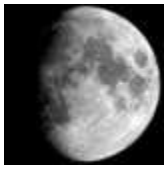

The moon depicted here is what phase.

a) waxing crescent
b) first quarter
c) waxing gibbous
d) waning gibbous
e) third quarter
f) waning crescent

Question 2: If a moon is between 50% and 100% illuminated it is a…

a) crescent moon.
b) gibbous moon.
c) new moon.
d) full moon.

Question 3: During a new moon what percent of the moon's entire surface (irrespective of how much we can see) is illuminated by the sun?

a) 0%
b) 25%
c) 50%
d) 75%
e) 100%

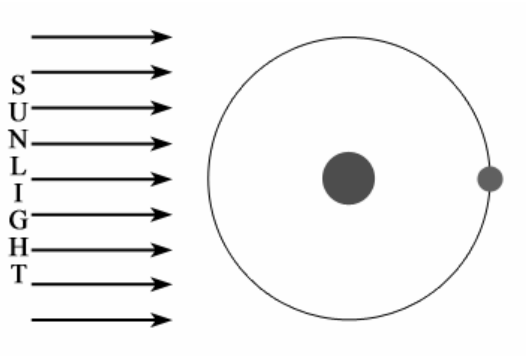

Question 4: What is the phase of the moon depicted above?

a) new
b) first quarter
c) third quarter
d) full

Question 5: If the moon is at its highest point at 12 AM…

a) it rose at about 6 AM and will set at about 6 PM.
b) it rose at about 6 PM and will at about 6 AM.
c) it did not rise earlier, it was always in the observer's sky that day.
d) it rose earlier at 12 PM and will set the following 12 PM.

Question 6:

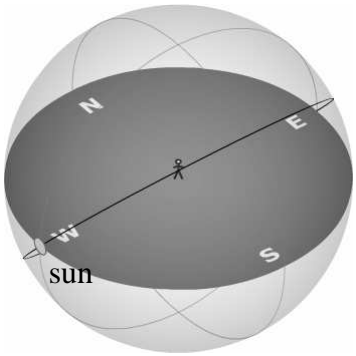

What is the time of day depicted in the figure to the right?

a) 12 AM
b) 6 AM
c) 12 PM
d) 6 PM

Question 7: If it is noon and a new moon for a particular observer a second observer on the opposite of the earth

a) will see a full moon.
b) will see a new moon.
c) won't see any moon in the sky at all.

Question 8: During the course of an evening…

a) the moon basically stays at the same phase.
b) the moon will go through 2 phases.
c) the moon will go through 3 phases.
d) the moon will go through all 8 phases.

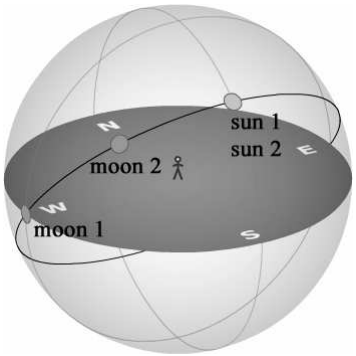

Question 9: Approximately how much time has elapsed between moon 1 and moon 2 in the figure above?

a) 3 hours
b) 6 hours
c) 1 day
d) 4 days
e) 7 days
f) 14 days

Question 10: Over the course of a month, about how much of the moon's surface can be photographed?

a) 25%
b) 50%
c) 75%
d) 100%